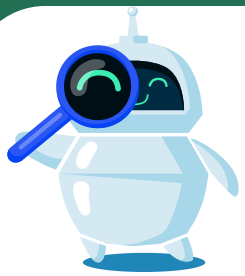

TESTEAZĂ-ȚI INTELIGENȚA!

Ce element mai poate face parte din mulțime?
Încercuiește răspunsul corect!

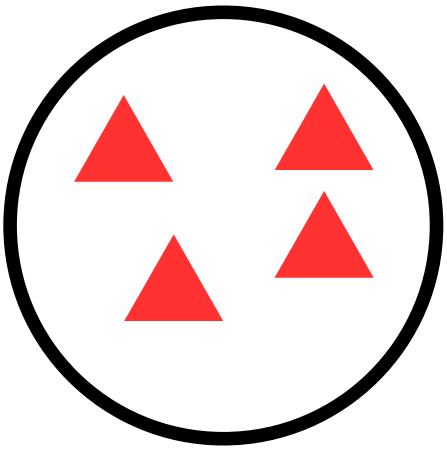

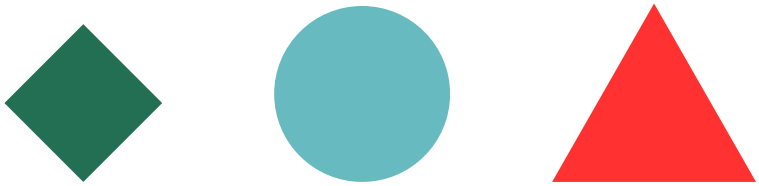

A) B) C)

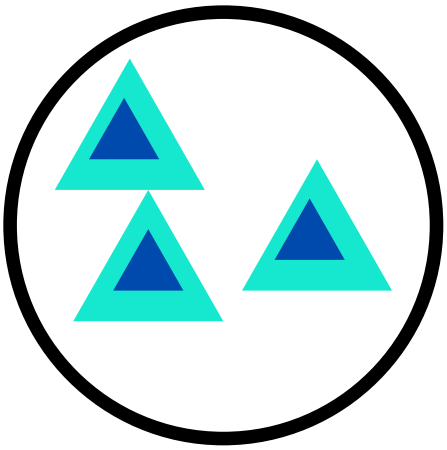

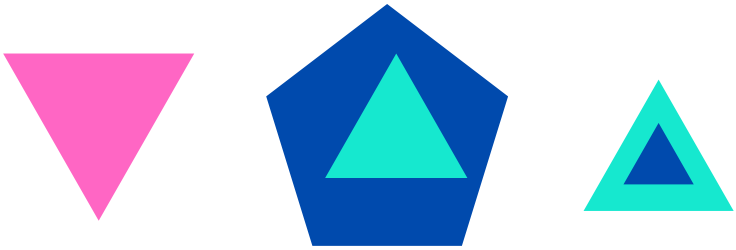

A) B) C)

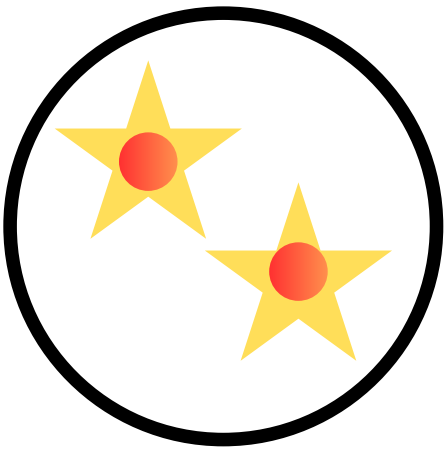

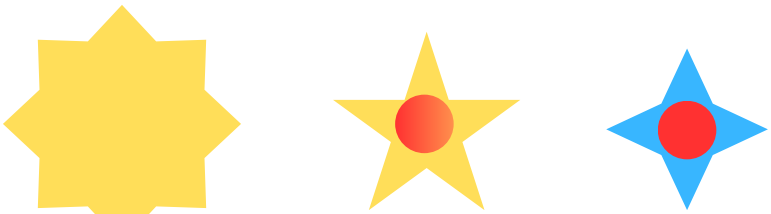

A) B) C)

NUME: DATA: